Prénom :

Diplôme 2

Les nombres jusqu'à 15

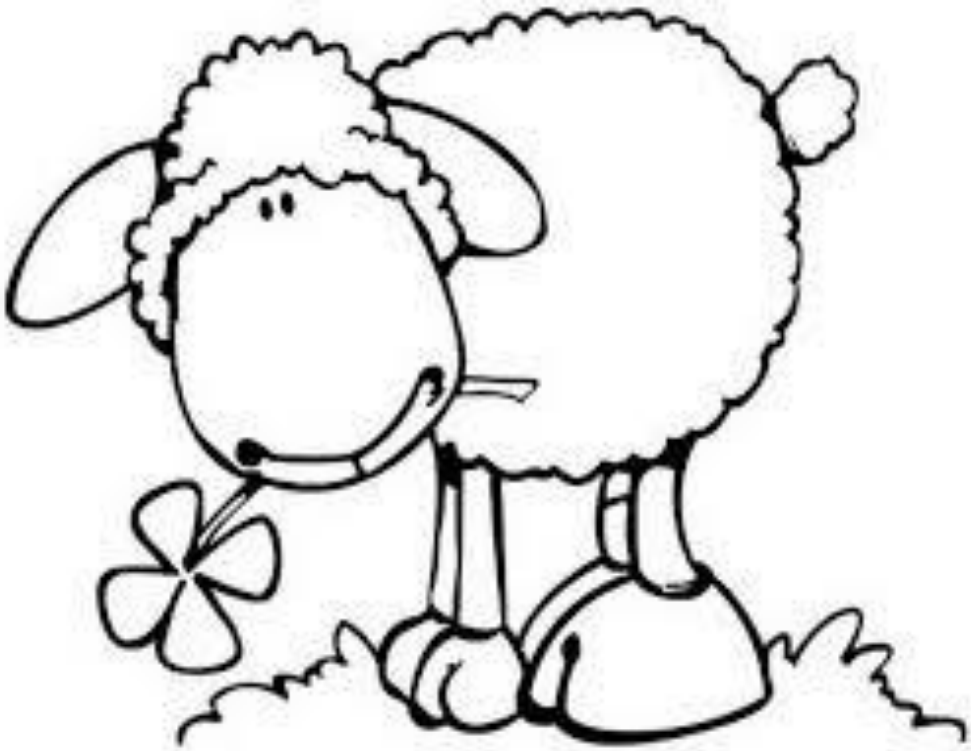

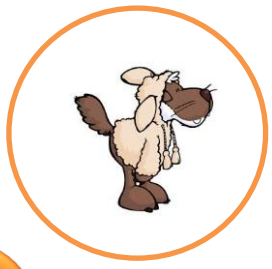

1

2

3

4

5

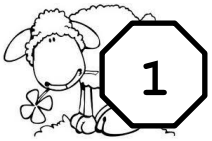

Prénom : _____

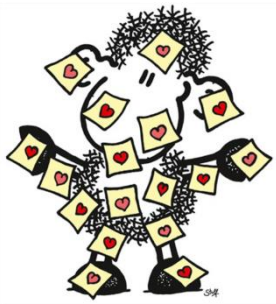

Complète la bande numérique.

3	4			7		9
		12		14		16

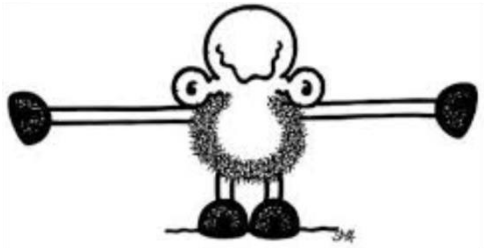

Ecris un nombre plus grand dans la case vide.

12	

7	

9	

11	

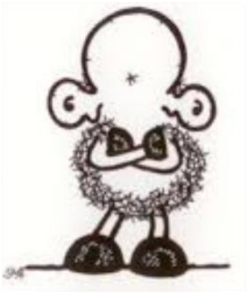

Colorie le plus petit nombre de chaque paire.

8	6

15	13

5	10

14	12

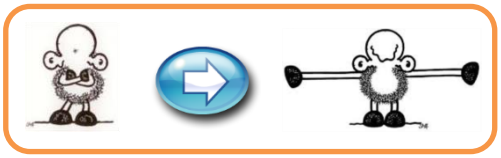

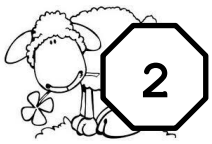

Ecris les nombre dans l'ordre croissant.

14 9 10

11 3

5 8 1

____ - ____ - ____ - ____ - ____ - ____ - ____ - ____

Prénom : _____

Ajoute au dessin :

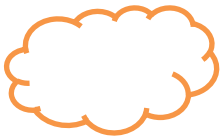	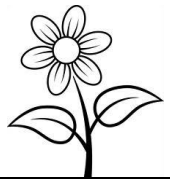	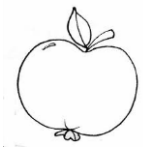	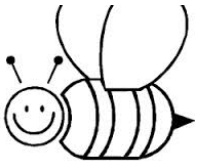
11	15	10	13

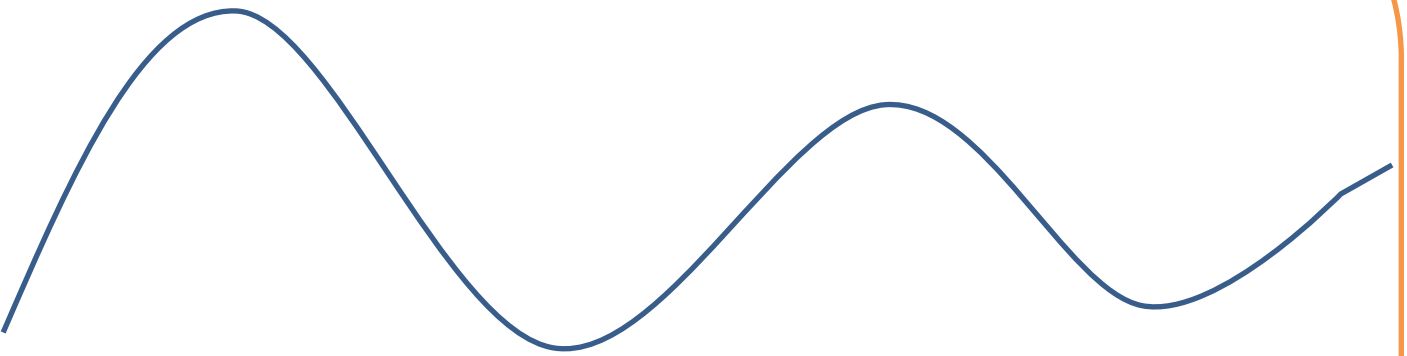

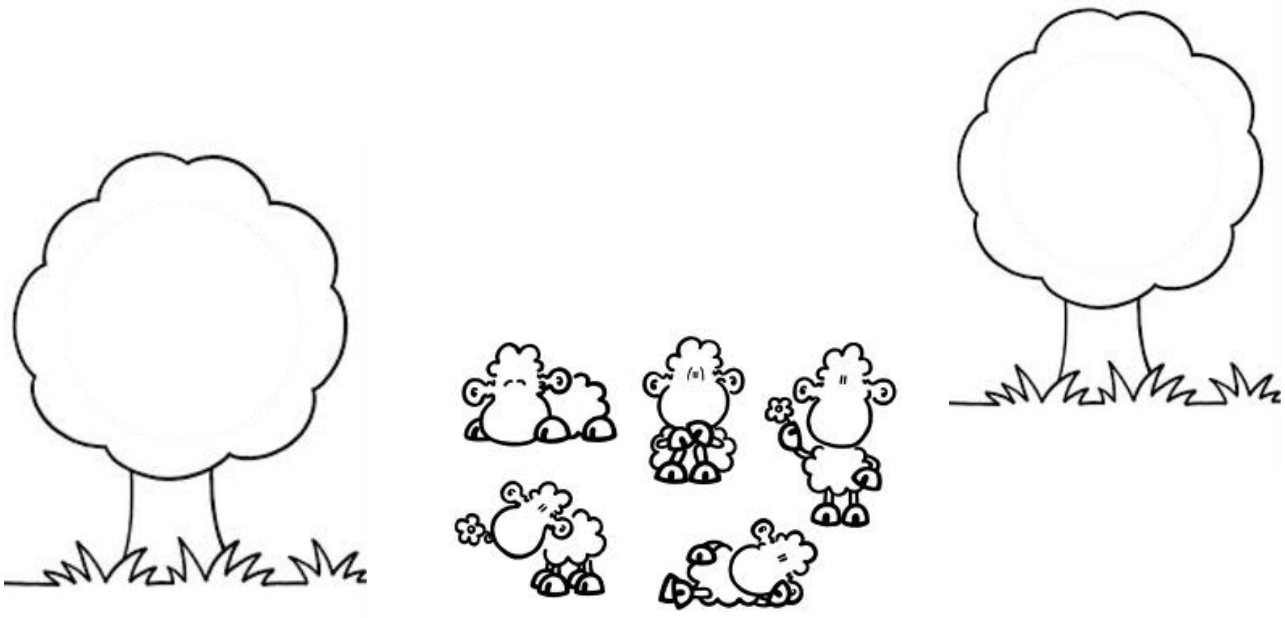

Prénom : _____

Relie les nombres de 1 à 15

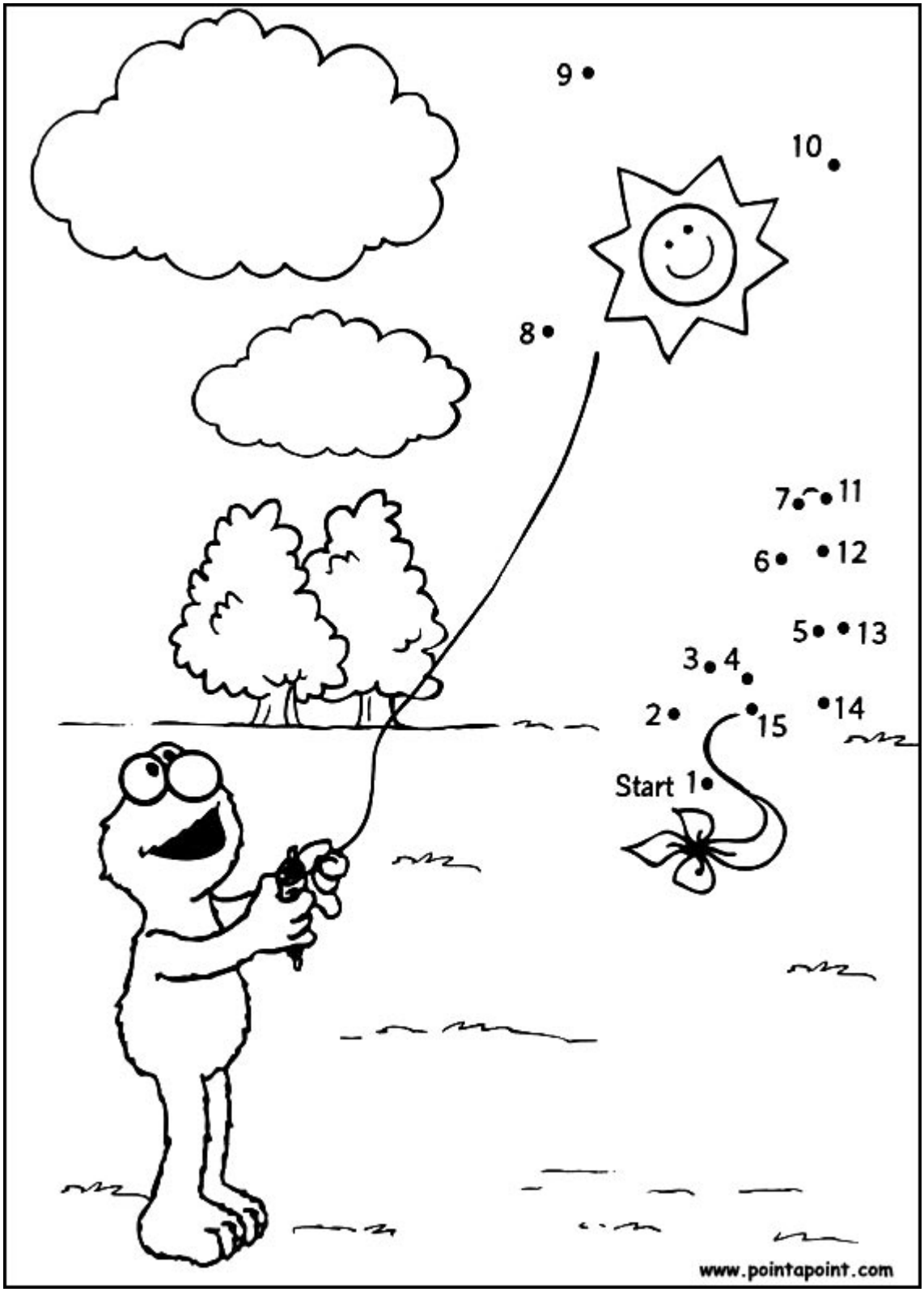

4

Prénom : _____

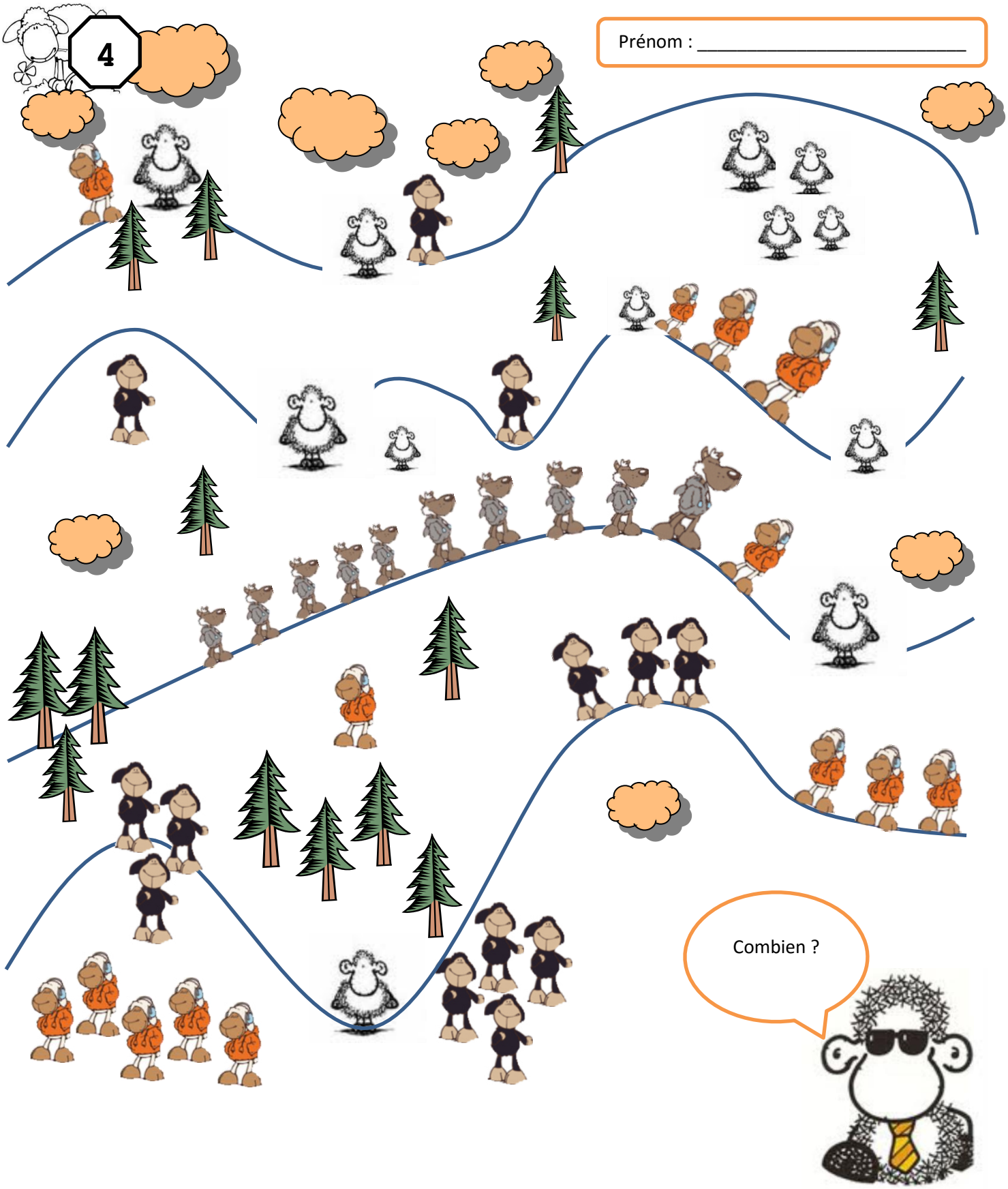

5

Prénom : _____

Dessine des poissons.

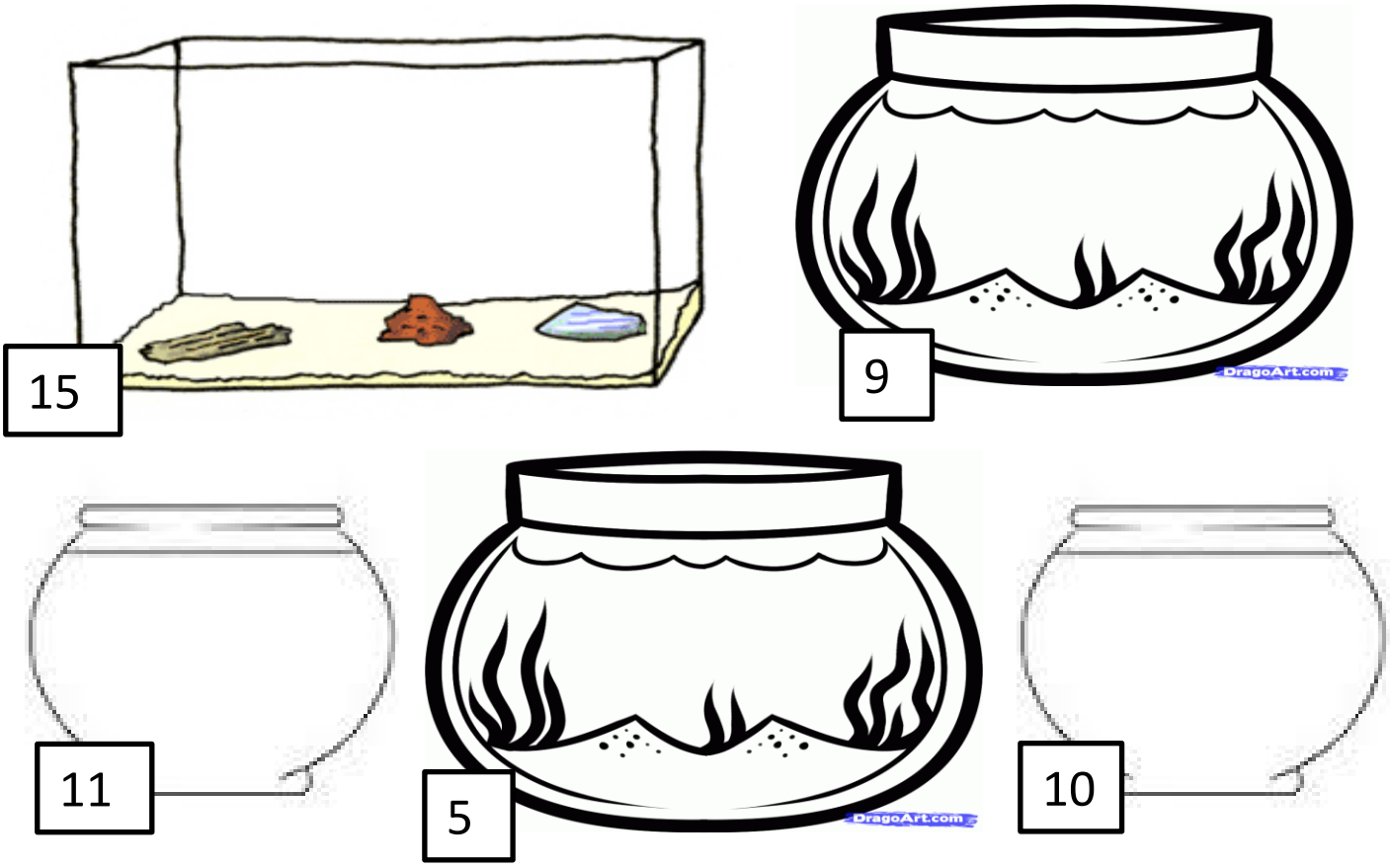

Ecris tous les nombres de 0 à 15.

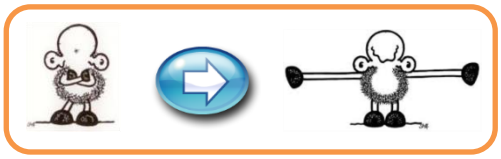

0	1						
8	9						

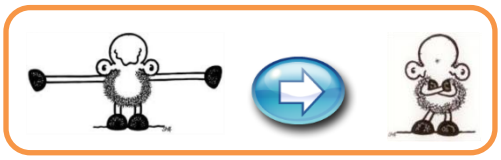

15	14						
7	6						